Calendar

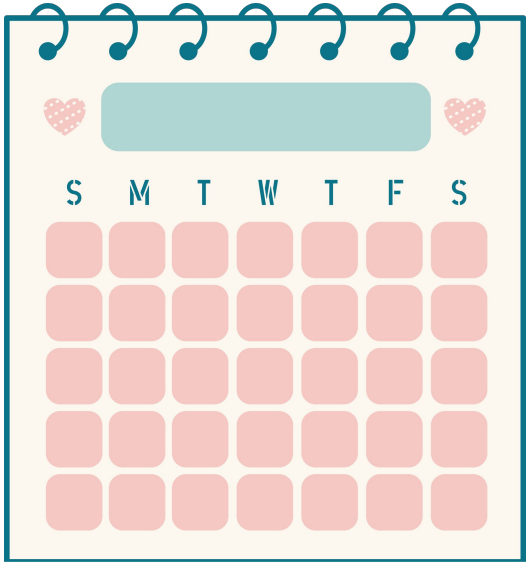

How many days have we been in school?

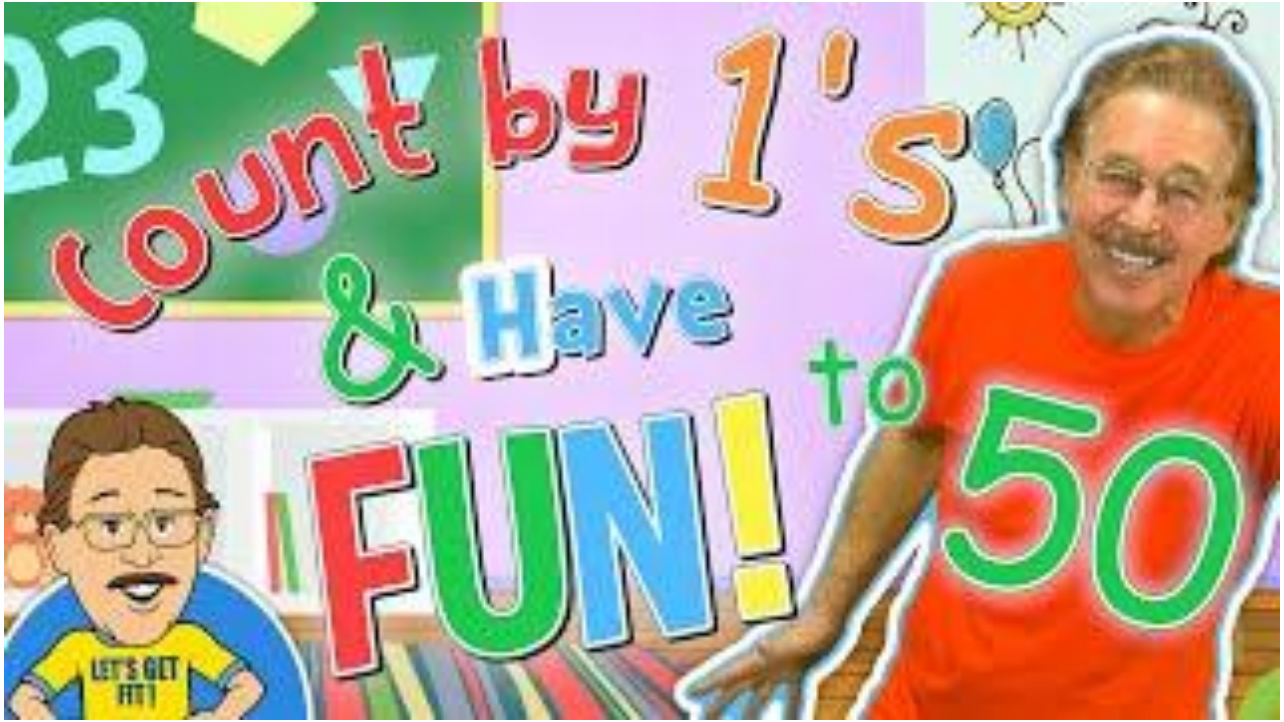

Let’s count!

23
Count by 1's
& Have
FUN!
to 50
LET'S GET FIT!

What do you notice?

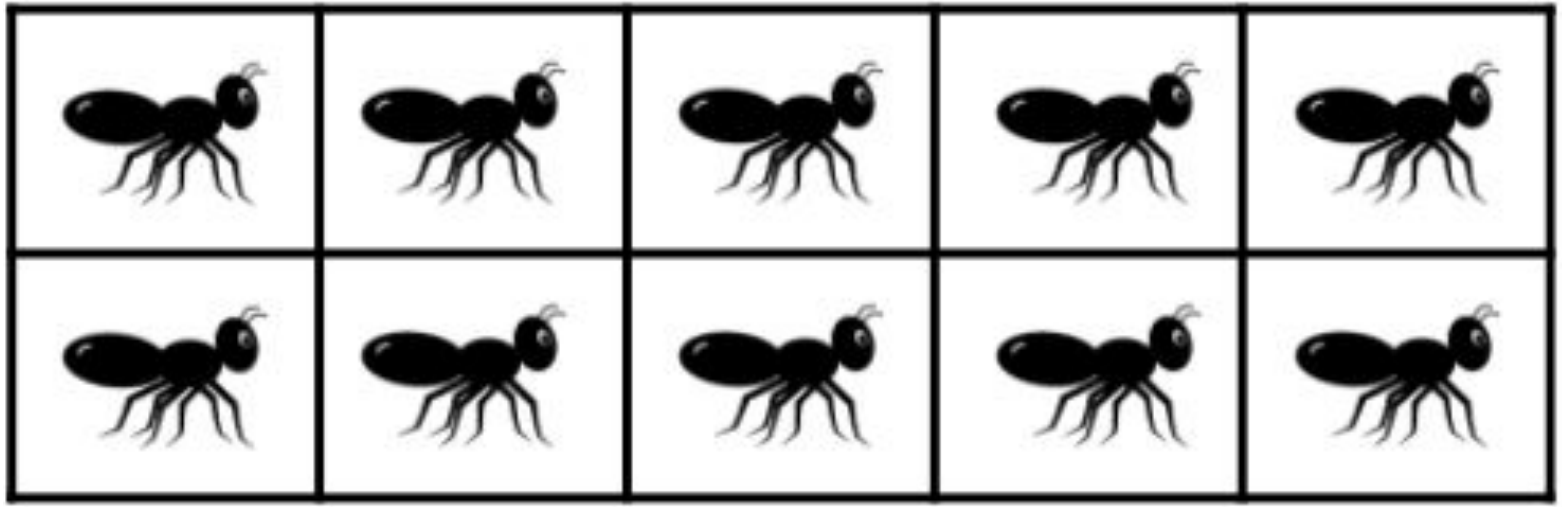

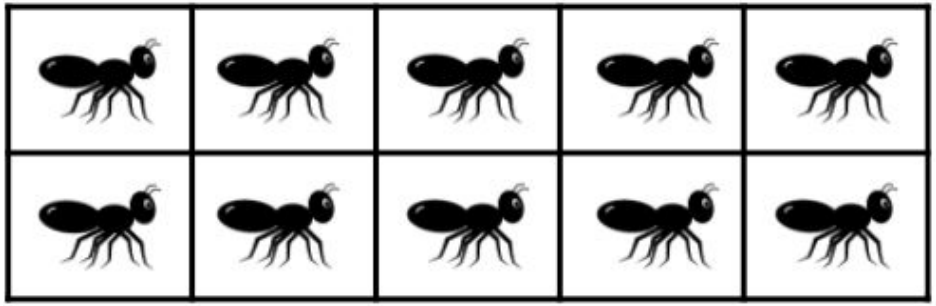

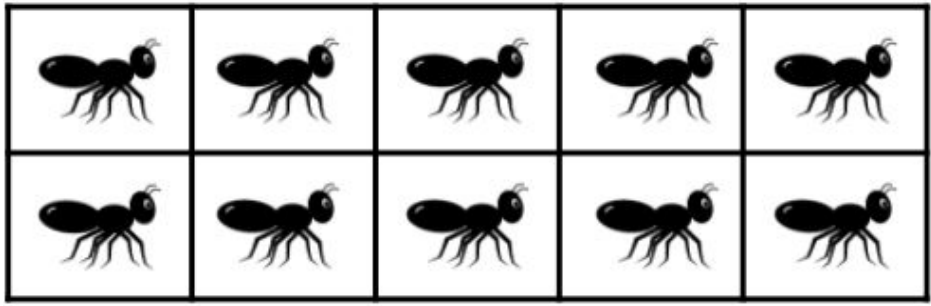

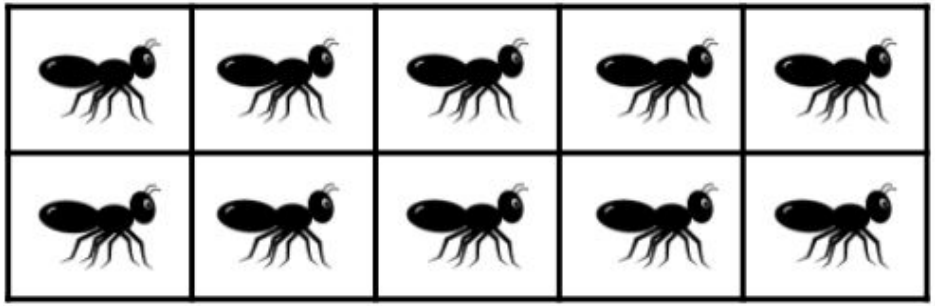

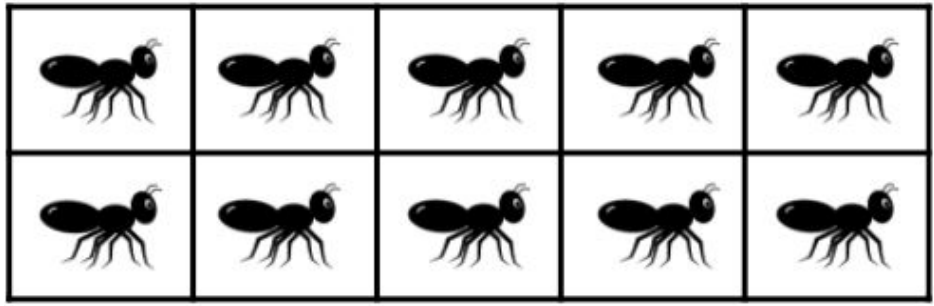

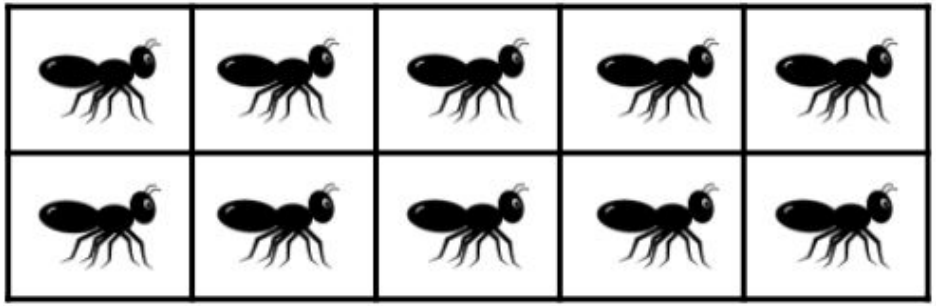

How many ants are there?

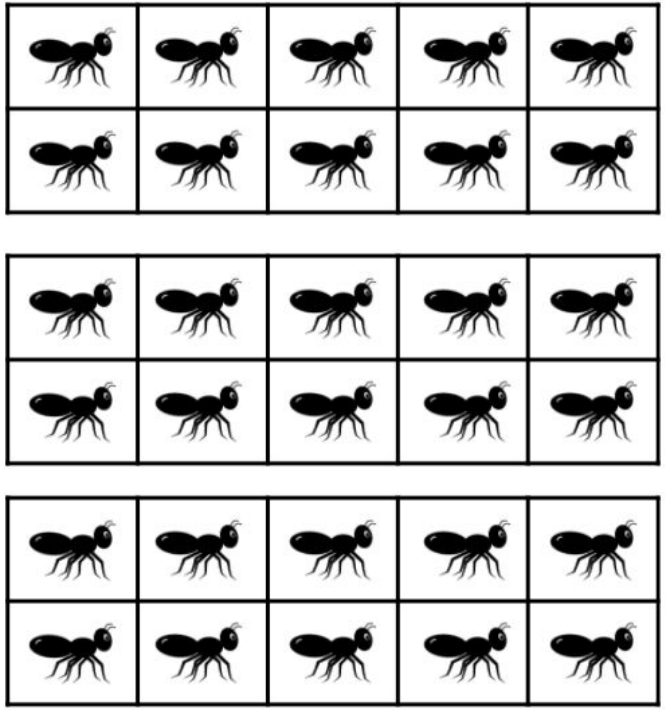

How many ants are there?

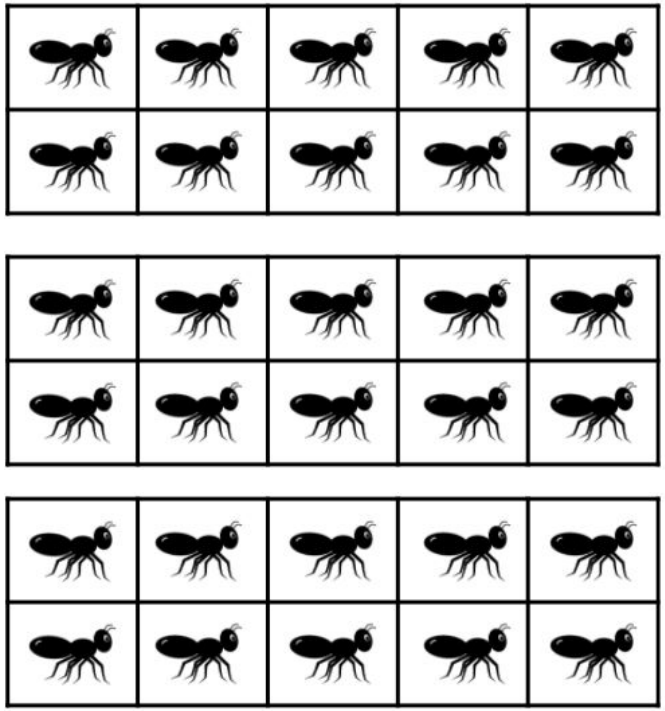

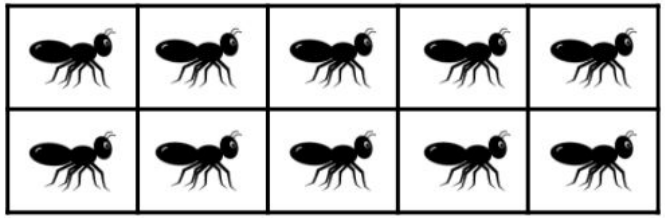

How many ants are there?

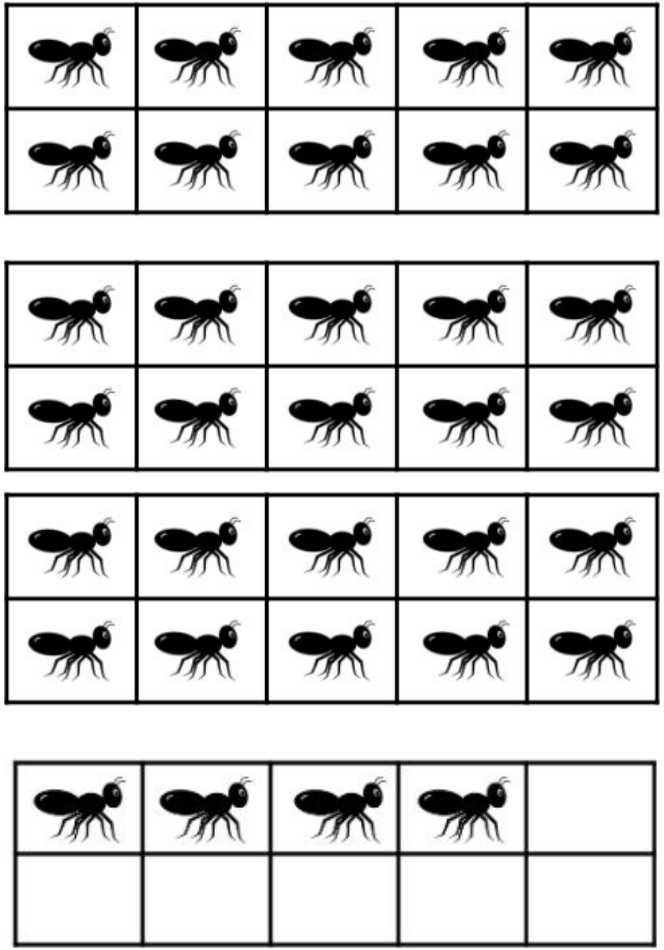

How many ants are there?

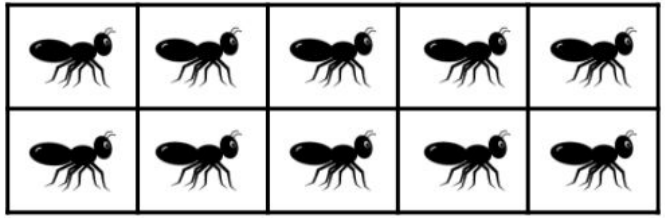

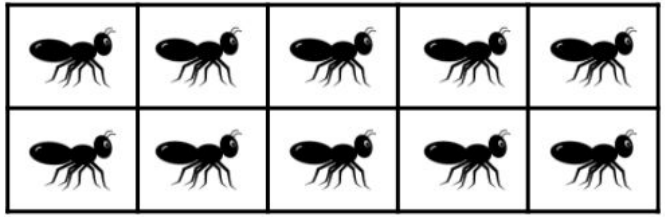

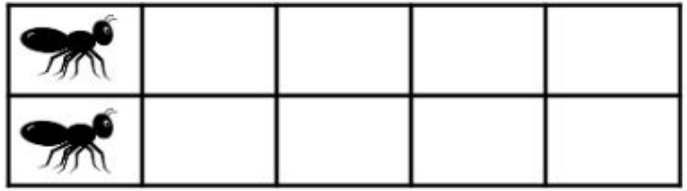

How many ants are there?

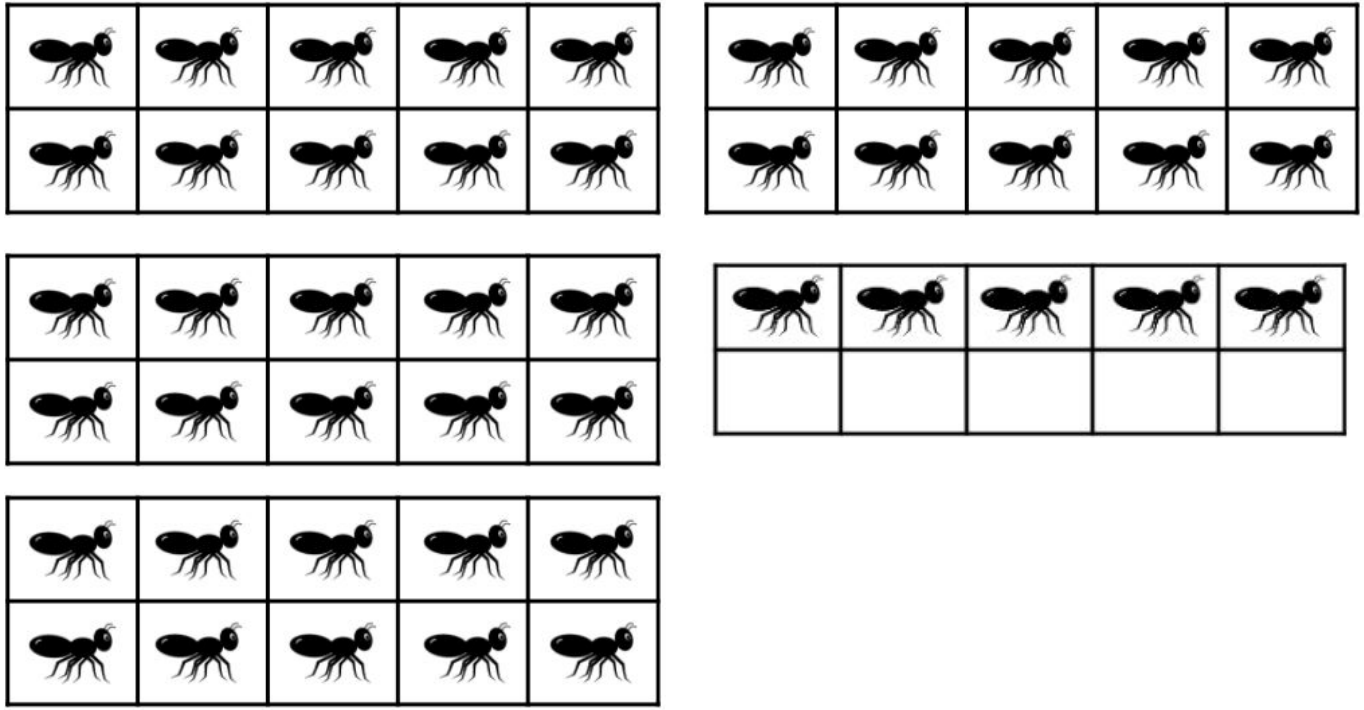

How many ants are there?

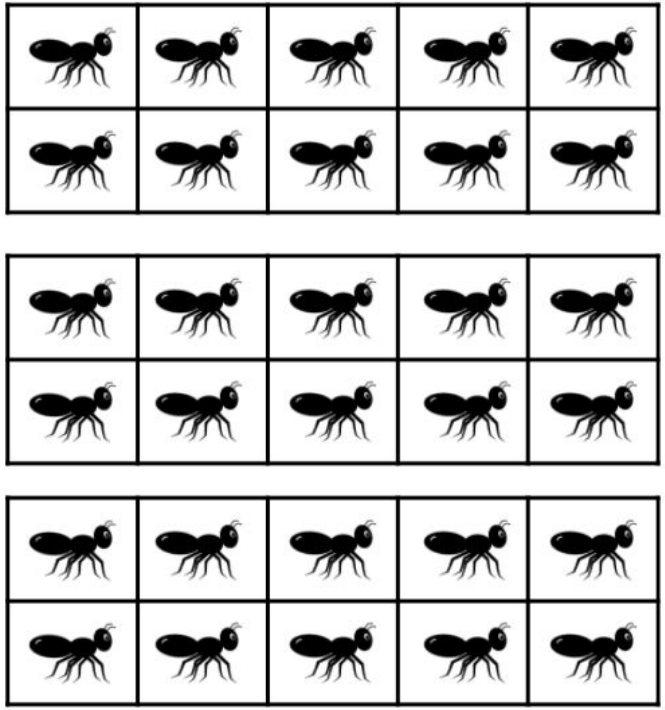

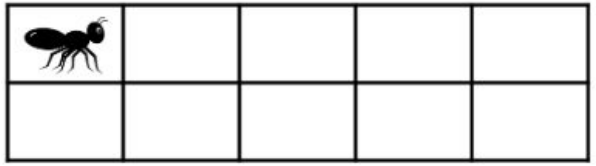

How many ants are there?

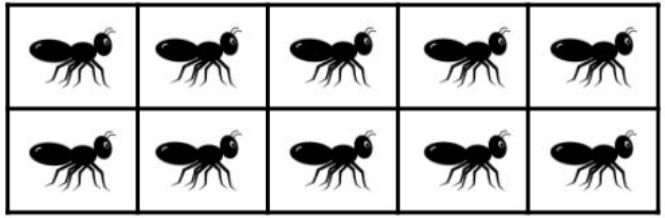

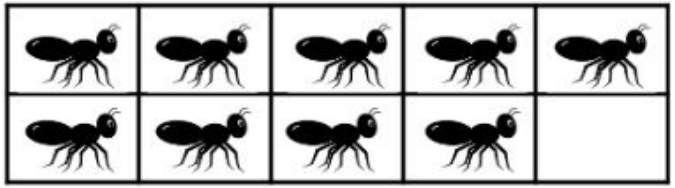

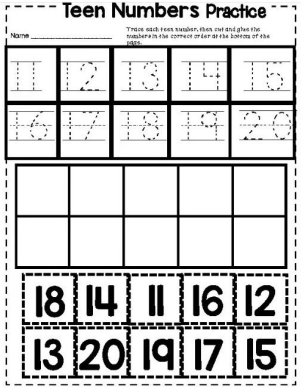

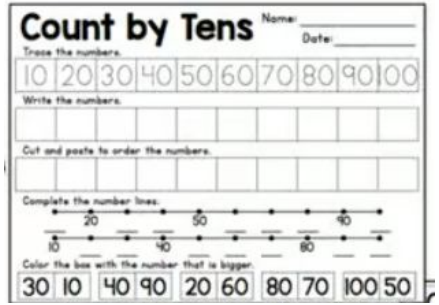

Teen Numbers Practice
Name
11 12 13 14 15
16 17 18 19 20
18 14 11 16 12
13 20 19 17 15

Count by Tens
Name:
Date:
Trace the numbers.
10 20 30 40 50 60 70 80 90 100
Write the numbers.
Cut and paste to order the numbers.
Complete the number lines.
20 50 90
10 40 80
Color the box with the number that is bigger.
30 10 40 90 20 60 80 70 100 50

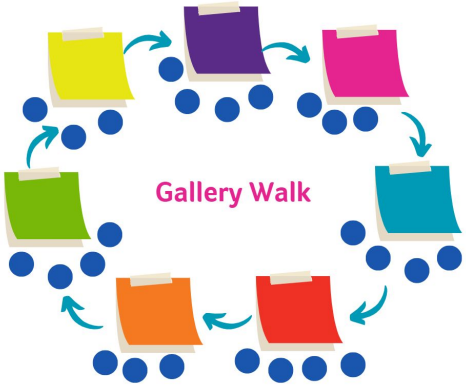
Gallery Walk

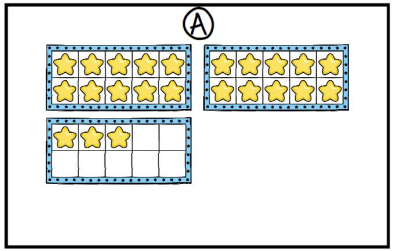
A

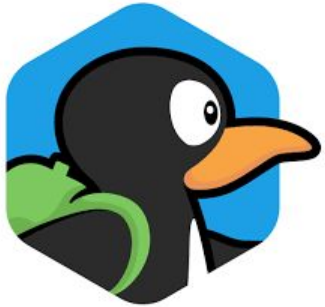

Red Table

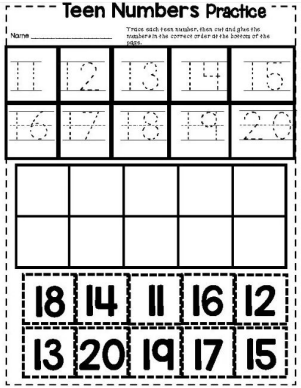

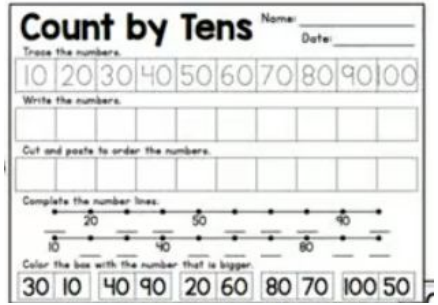

Blue Table

Math Centers

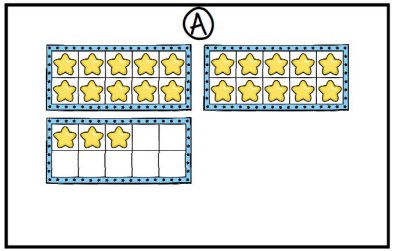

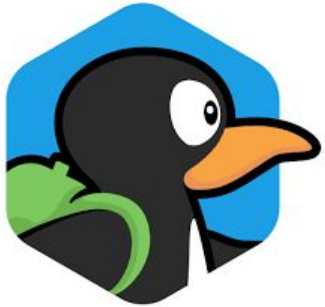

Yellow Table

Green Table